3/4 Ironbark – Homework: Term 1, Week 8

Each night – tick when complete	Monday	Tuesday	Wednesday	Thursday
○ **Spelling** – Look, cover, say, write, check				
○ **Maths facts** – quiz yourself, out of order if you can!				
○ **Read** – pick something to read for about 20 minutes				

☐ OPTIONAL: Each week, you can choose to complete one or two activities from the 'Optional Enrichment Activities' grid. Visit the class blog website at http://clevercookies.edublogs.org for more activities and ideas.

Punctuate This:

st patricks day 2019 occurs on sunday, march 17 it is an observance of the death of St patrick the patron saint of ireland what began as a religious feast day in the 17th century has evolved into a variety of festivals across the globe celebrating irish culture with parades special foods music dancing and a whole lot of green

Vocabulary:

*Synonyms are words with the same meaning. Choose 8 words from **your** spelling list, and try and think of synonyms for them (for example: said → told)*

1.	5.
2.	6.
3.	7.
4.	8.

Reading Scavenger Hunt:

Find and read something from around the house that meets each of these categories:

- Something with numbers: _____
- Something with instructions: _____
- Something with pictures: _____
- Something with characters: _____
- Something with facts: _____

Maths

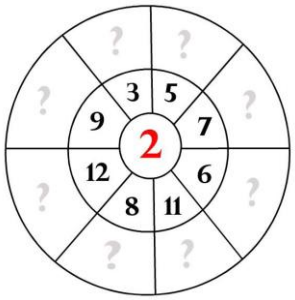

How quickly can you solve these multiplication wheels?

Time:

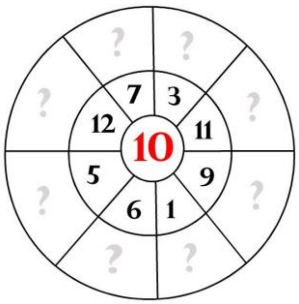

Time:

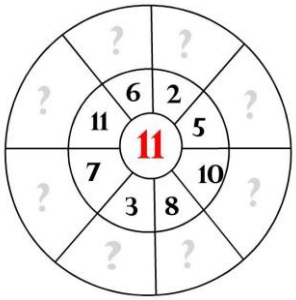

Time:

Spelling

YEAR 3 – RULE WORDS	igh night light tight might bright fright eight neigh weight sleigh
YEAR 4 – RULE WORDS	ci as sh special ancient facial social precious vicious delicious efficient proficient sufficient
PERSONAL	

Maths Facts

x	÷
8 X 1 = 8	8 ÷ 8 = 1
8 X 2 = 16	16 ÷ 8 = 2
8 X 3 = 24	24 ÷ 8 = 3
8 X 4 = 32	32 ÷ 8 = 4
8 X 5 = 40	40 ÷ 8 = 5
8 X 6 = 48	48 ÷ 8 = 6
8 X 7 = 56	56 ÷ 8 = 7
8 X 8 = 64	64 ÷ 8 = 8
8 X 9 = 72	72 ÷ 8 = 9
8 X 10 = 80	80 ÷ 8 = 10
8 X 11 = 88	88 ÷ 8 = 11
8 X 12 = 96	96 ÷ 8 = 12

Mathematical Problem Solving

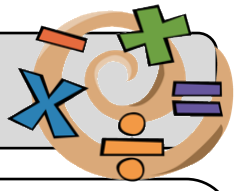

There are 45 bird families living near the mountain. If 21 bird families flew away for winter, how many bird families were left near the mountain?

or

Jenny's parents bought her 621 pencils and she gave 387 of those to her friends, how many pencils were left for her to use?

Draw a diagram (visualise and plan)	**Number sentence** (what will you solve)
Working out (prove your thinking)	**Answer in words**